3D Shape Chart

HW for Tuesday Night 4/4

Name_____Hr____

Fill in the missing information:

Shape	Edges	Faces	Vertices
1. 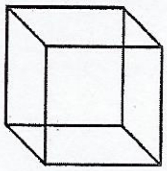			
2. 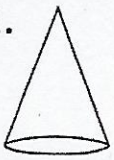			
3. 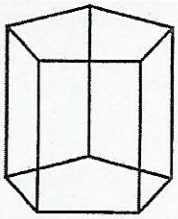			
4. 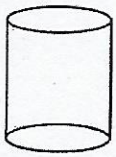			
5. 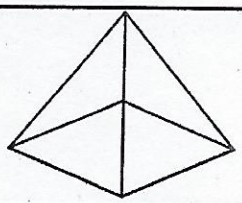			
6. 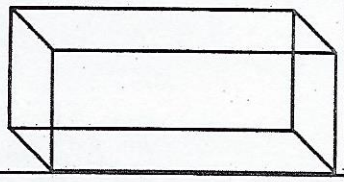			
7. 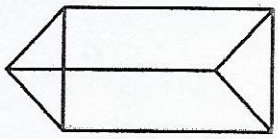			
8. 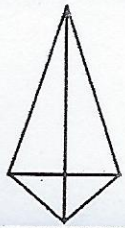			